24. Bedrohte Felder

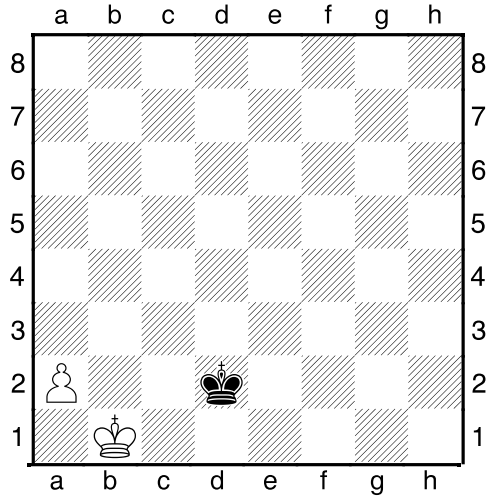

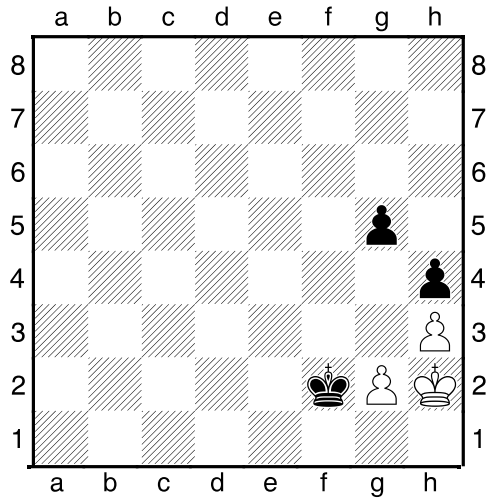

Welche Felder bedroht Weiß?

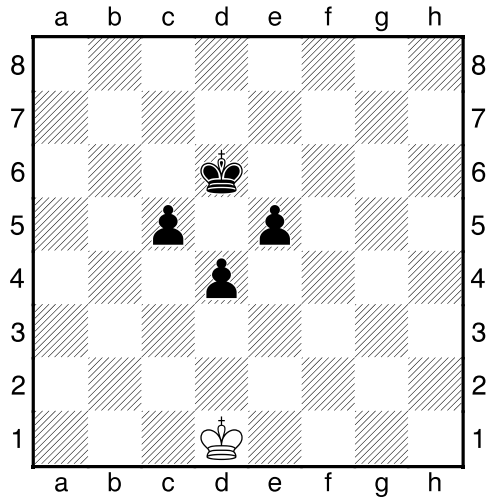

Welche Felder bedroht Weiß?

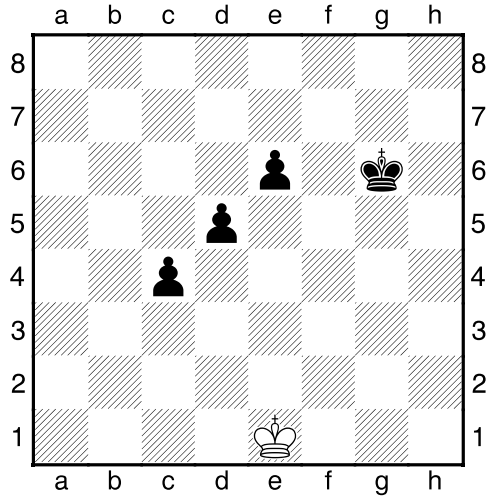

Welche Felder bedroht Schwarz?

Welche Felder bedroht Schwarz?